Map of Cities in the United Kingdom

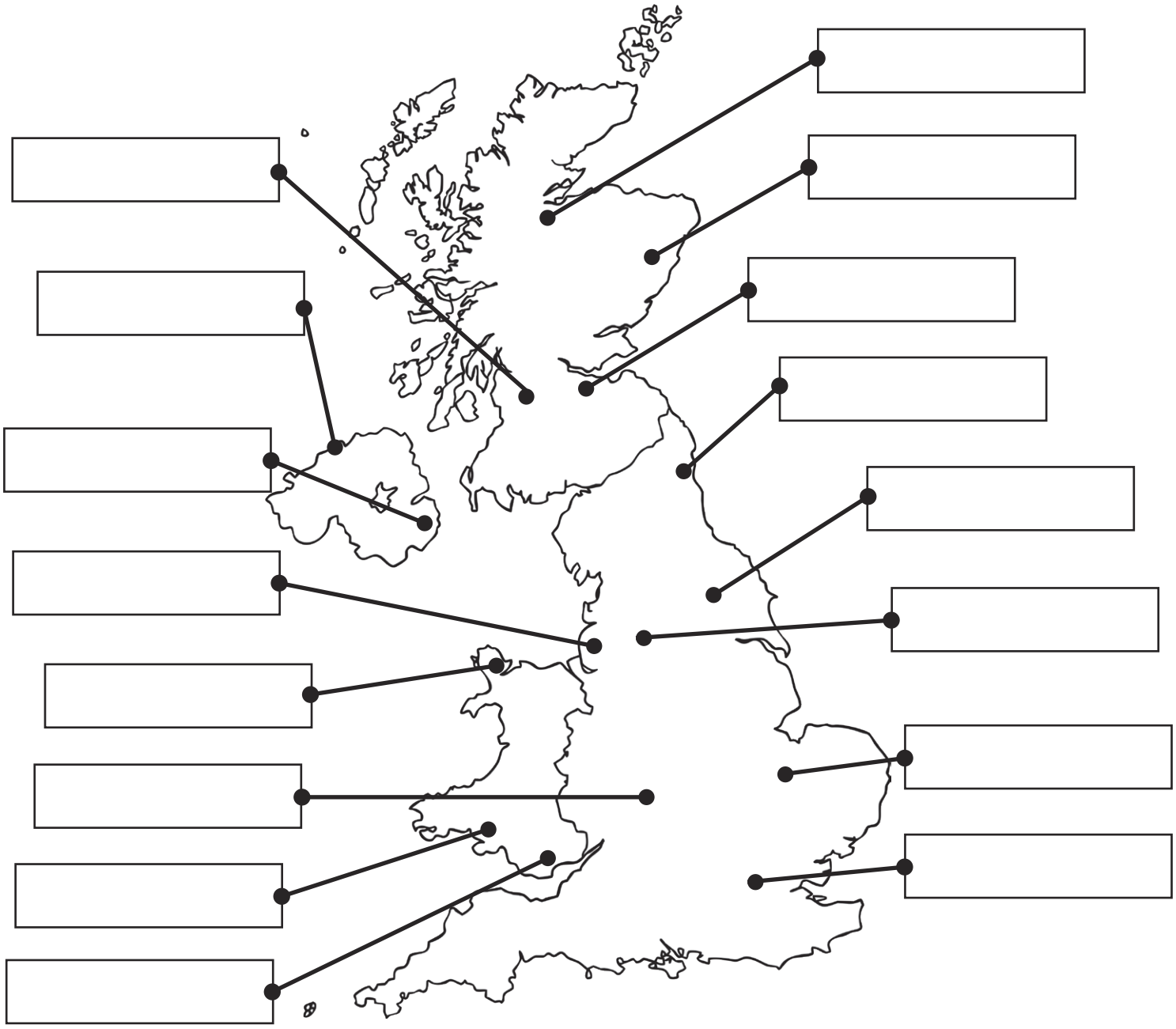

Can you locate these cities on your map? Don't forget to label with capital letters!

London	Cardiff	Edinburgh	Belfast	Cambridge
York	Newcastle	Manchester	Birmingham	Glasgow
Aberdeen	Swansea	Derry-Londonderry	Bangor	Inverness	Liverpool

Extension: Which of these cities has the largest population? Which has the smallest population? Use books and the internet to help you find the answer.

Map of Cities in the United Kingdom

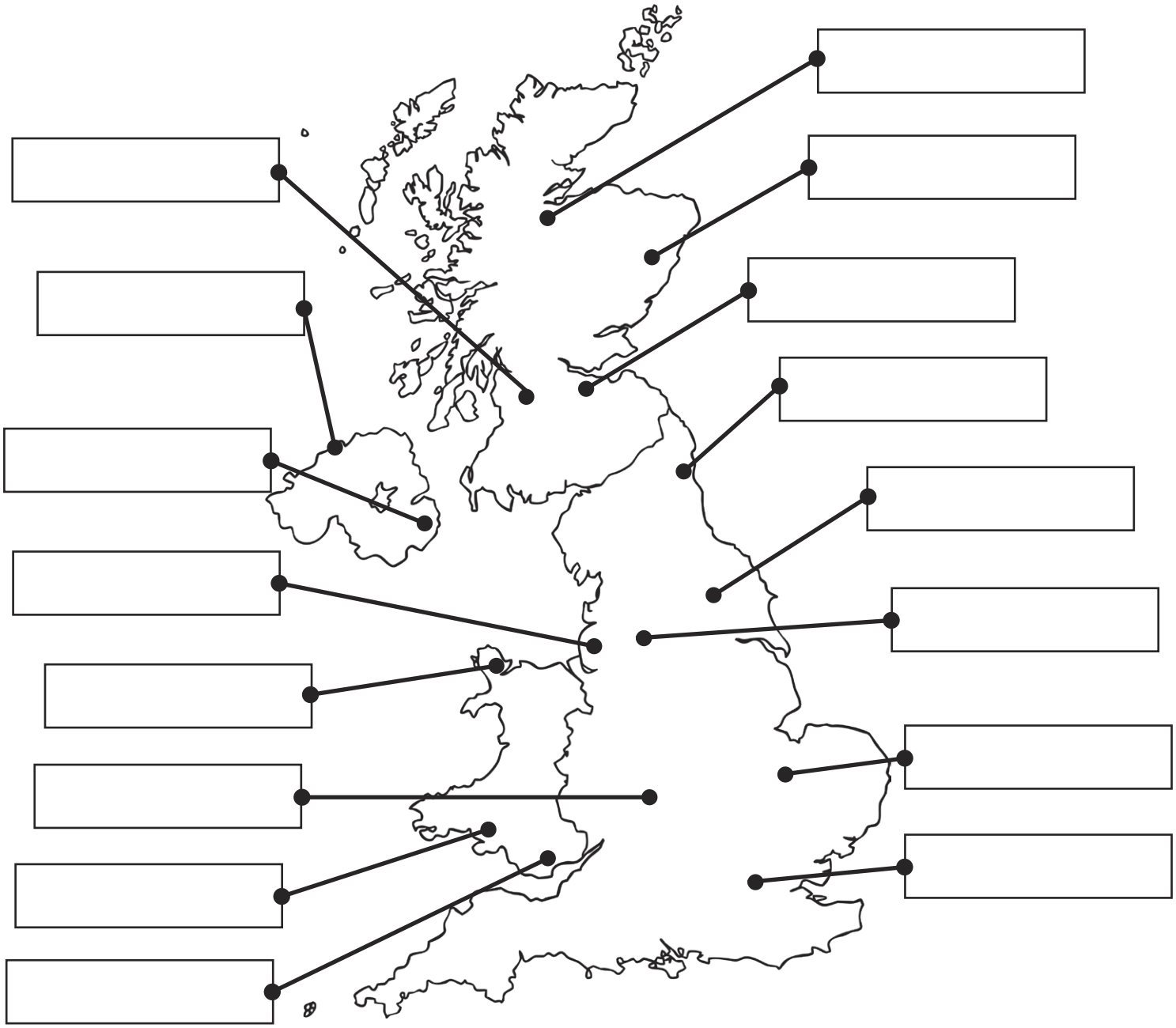

Find out the name of the cities marked on your map below and label them,
Don't forget to use capital letters!

Extension: Choose one of these cities to research. Find out 5 interesting facts about the city you choose.

Map of Cities in the United Kingdom

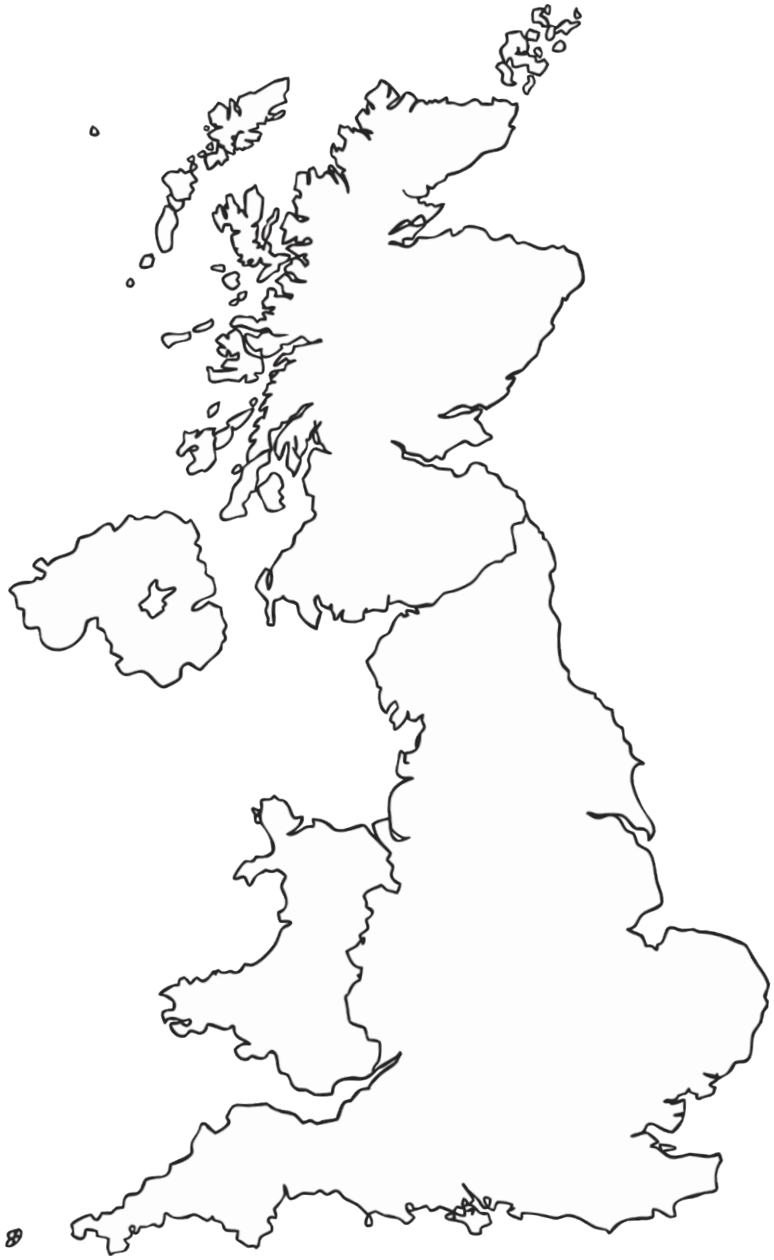

Can you locate these cities on your map? Don't forget to label with capital letters.

London	Cardiff	Edinburgh	Belfast	Cambridge
York	Newcastle	Manchester	Birmingham	Glasgow
Aberdeen	Swansea	Derry-Londonderry	Bangor	Inverness	Liverpool

Extension: Choose two different cities. Compare them and write notes about what is similar and what is different about them.

Answers

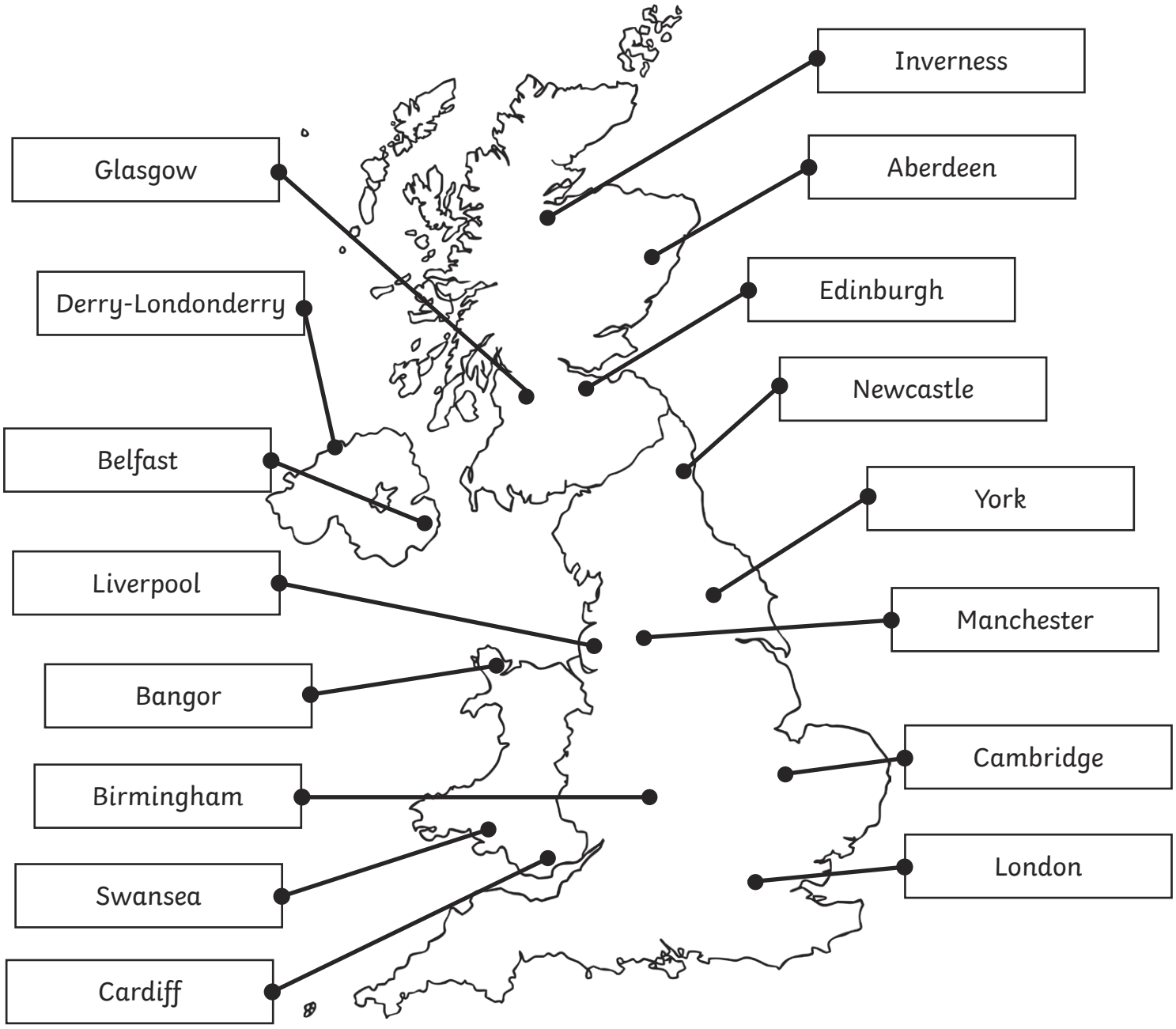

London	Cardiff	Edinburgh	Belfast	Cambridge	
York	Newcastle	Manchester	Birmingham	Glasgow	
Aberdeen	Swansea	Derry-Londonderry	Bangor	Inverness	Liverpool

visit twinkl.com